KEC

K Education Centre

© K Education Centre

GCSE Maths - Higher

Pythagoras Theorem And Trigonometry -3

Assignment Questions

©KEducationCentre
Year 2022

Pythagoras Theorem And Trigonometry -3

Q1: Calculate the value of side or angle marked y

a)

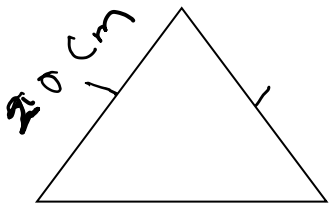

b)

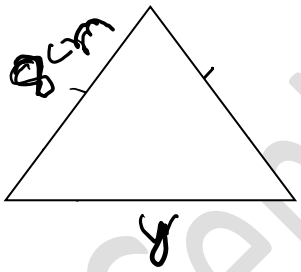

Q2: Calculate the area of the following triangles

a)

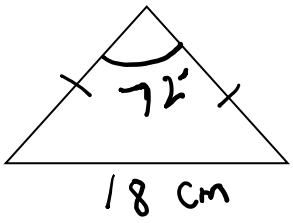

b)

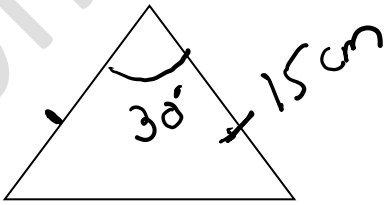

Q3

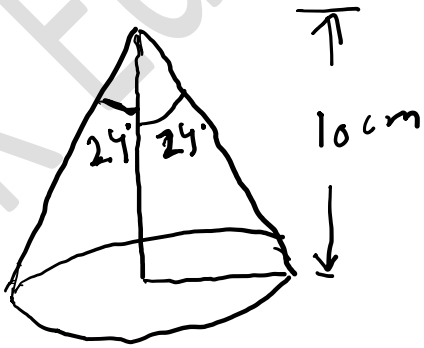

: Find the volume of the cone :

Q4:

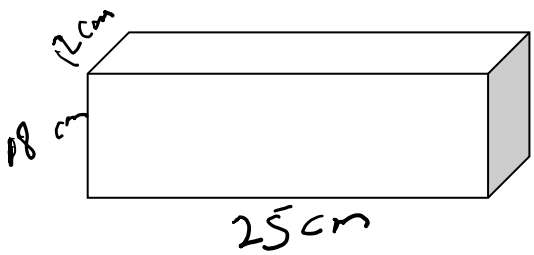

What is the longest piece of straight wire that can be fit into box measuring 25 cm by 12 cm by 18 cm ?

© K Education Centre